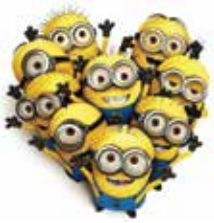

minions multiplication

fill in the empty boxes (dots/numbers) in each row using the example on top

FACTORS (the multiplication problem)	**REPEATED ADDITION** (Add the first number as many times as the second number)	**GROUPS** (make number of groups of the first number with quantity of second number)	**ARRAY** (make a grid with first number columns and second number rows)	**PRODUCT** (the answer)
3 X 2	3 + 3			6
4 X 3	4 + 4 + 4			
2 X 4				